FOR OFFICIAL USE

| | | | | | |
|---|---|---|---|---|---|
| | | | | | |

N5

National Qualifications 2019

Mark

# X862/75/01 Practical Woodworking

FRIDAY, 3 MAY

2:00 PM – 3:00 PM

*X862750 1*

**Fill in these boxes and read what is printed below.**

Full name of centre

Town

Forename(s)

Surname

Number of seat

Date of birth

Day Month Year

Scottish candidate number

**Total marks — 60**

Attempt ALL questions.

Write your answers clearly in the spaces provided in this booklet. Additional space for answers is provided at the end of this booklet. If you use this space you must clearly identify the question number you are attempting.

Use **blue** or **black** ink.

Before leaving the examination room you must give this booklet to the Invigilator; if you do not, you may lose all the marks for this paper.

SQA ©

*X862750101*

MARKS | DO NOT WRITE IN THIS MARGIN

**Total marks — 60**

**Attempt ALL questions**

**1.** A bathroom cabinet is shown.

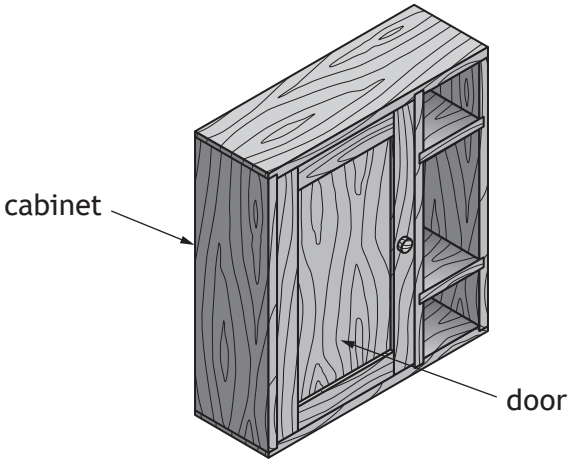


The door frame of the cabinet was manufactured using the mortise and tenon joint shown.

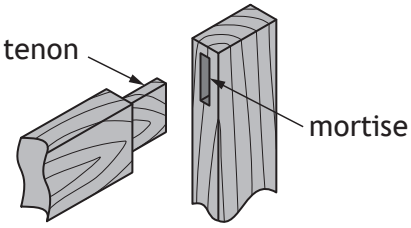


The mortise gauge shown below was one of the tools used to mark out the joint.

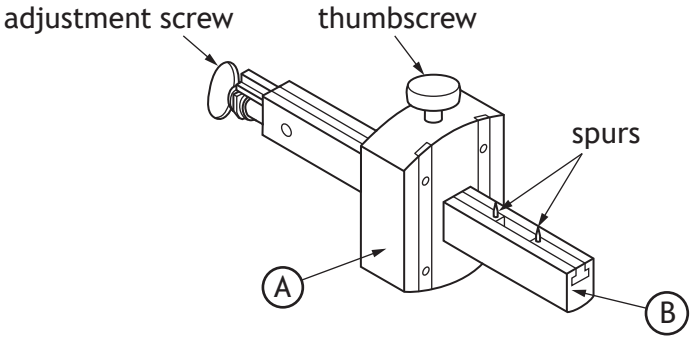


(a) Name the parts labelled A and B in the diagram.

(i) A _____ **1**

(ii) B _____ **1**

* X 8 6 2 7 5 0 1 0 2 *

**1. (continued)**

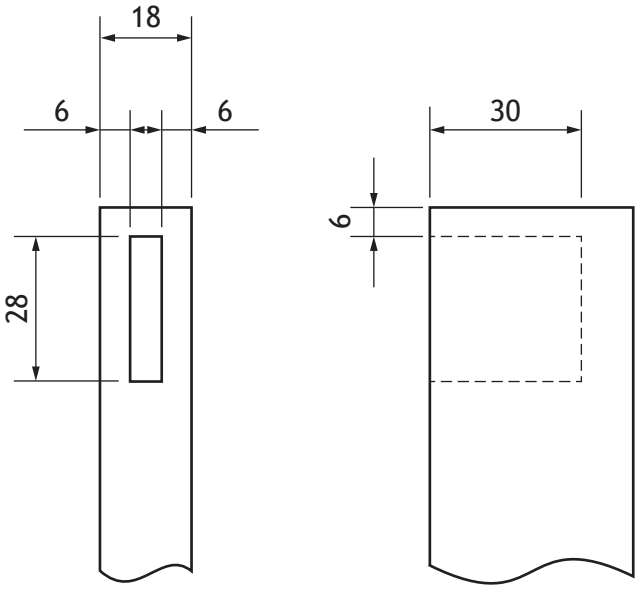

The mortise was marked out using the working drawing shown below.

**Note: All sizes are in millimetres.**

Elevation End Elevation

(b) State the distance set between the spurs on the mortise gauge. **1**

_____ mm

**[Turn over**

**1. (continued)**

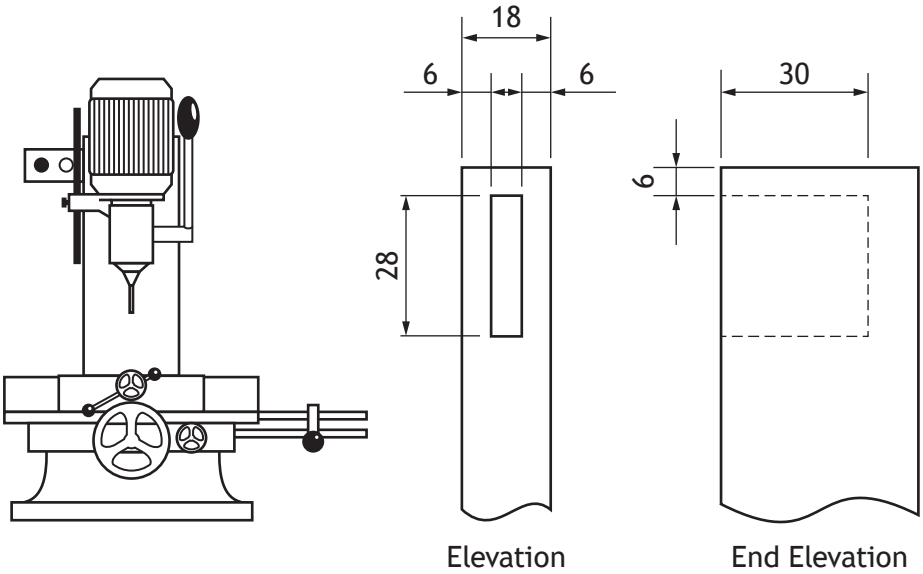

The mortise machine shown below was used to cut the mortise for the door frame.

**Note: All sizes are in millimetres.**

(c) Describe how to set up the mortise machine to cut the mortise to the correct depth. **2**

You may use sketches to support your answer. You must give dimensions in your answer.

MARKS | DO NOT WRITE IN THIS MARGIN

**1. (continued)**

(d) State three health and safety checks that should be carried out **on the mortise machine** before switching it on. **3**

Check 1 _____

_____

Check 2 _____

_____

Check 3 _____

_____

A rebate joint was chosen for the corner of the cabinet instead of a butt joint. Both joints are shown below.

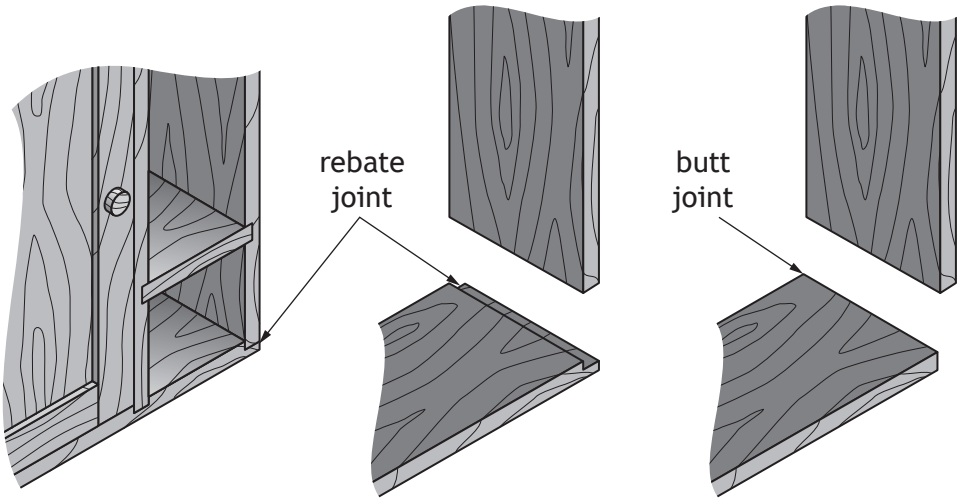


(e) Explain why a rebate joint was chosen instead of a butt joint. **2**

_____

_____

_____

_____

**[Turn over**

**1. (continued)**

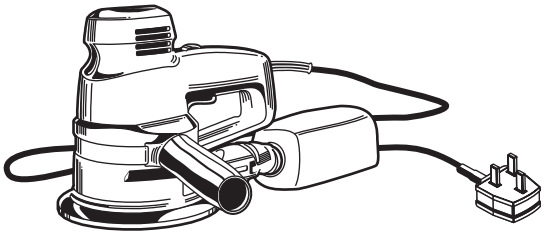

The cabinet was sanded with the orbital sander.

(f) State two health and safety checks that should be carried out **on the orbital sander** before switching it on. **2**

Check 1 _____

_____

Check 2 _____

_____

**1. (continued)**

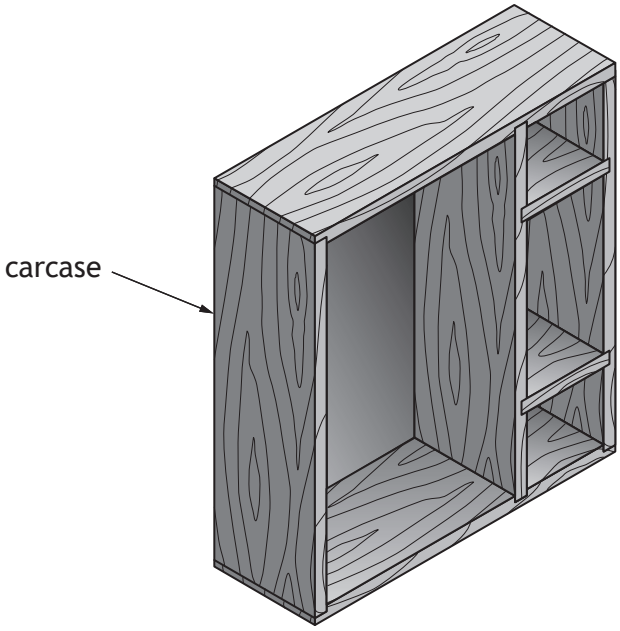

When the bathroom cabinet was assembled it was essential to ensure the carcase was square.

(g) Describe how you would **measure** the bathroom cabinet to find out if it was square. **1**

You may use sketches to support your answer.

MARKS | DO NOT WRITE IN THIS MARGIN

**2.**

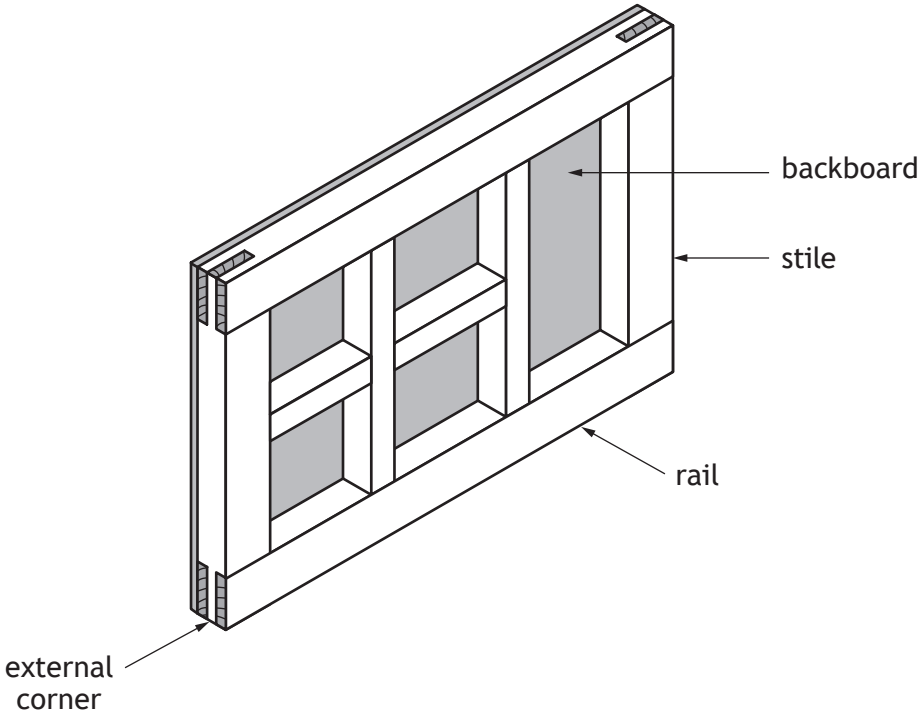

A wooden picture frame is shown.

A softwood was chosen for the picture frame.

(a) Describe three environmental reasons for this choice. **3**

Reason 1 _____

_____

Reason 2 _____

_____

Reason 3 _____

_____

MARKS | DO NOT WRITE IN THIS MARGIN

**2. (continued)**

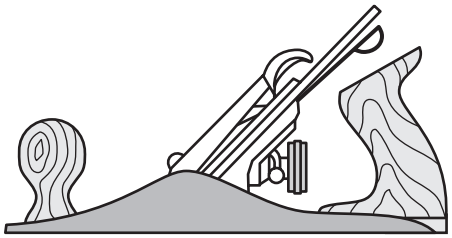

The smoothing plane shown was used to plane the rails to the correct width.

(b) Describe how to set up the smoothing plane before use. **2**

You may use sketches to support your answer.

**[Turn over**

**2. (continued)**

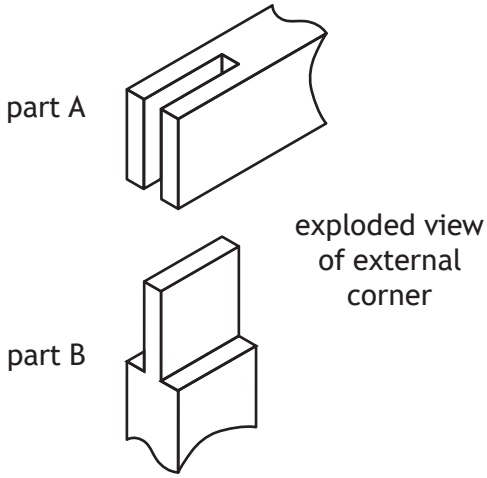

The joint used to construct the four external corners of the picture frame is shown.

(c) Name this joint. **1**

_____

**2. (continued)**

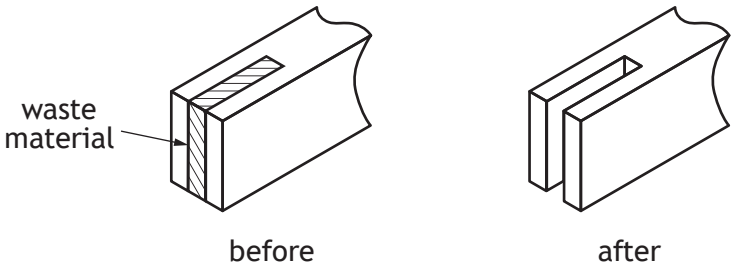

**Part A** of the joint used to construct the external corners of the picture frame is shown.

**part A**

(d) Describe **two** stages in removing the waste material from **part A** using hand tools. **2**

You may use sketches to support your answer.

**[Turn over**

**2.**

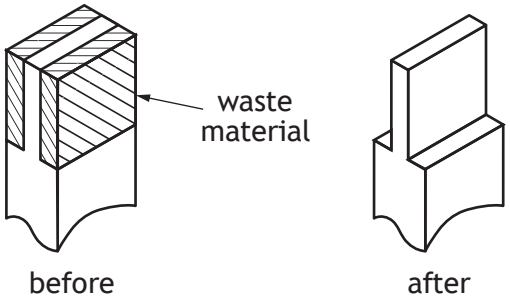

**(continued)**

**Part B** of the joint used to construct the external corners of the picture frame is shown.

**part B**

(e) State which **hand tool** was used to remove the waste material from part B. **1**

_____

**2.**

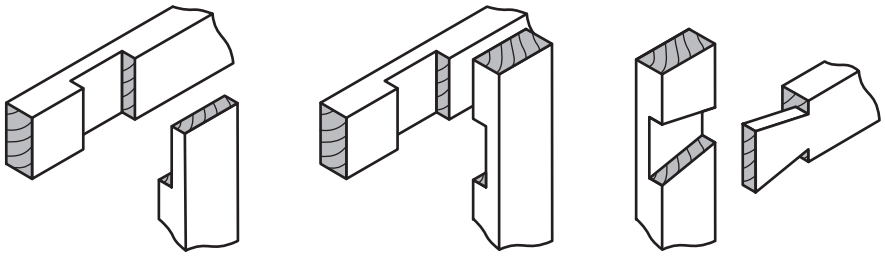

**(continued)**

The following joints were considered for use in the construction of the picture frame.

joint A joint B joint C

(f) Name the joints shown above. **3**

Joint A _____

Joint B _____

Joint C _____

The following tools were used in the manufacture of the picture frame.

tool A

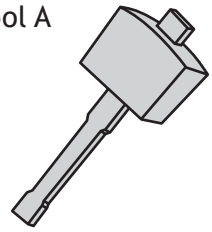

tool B

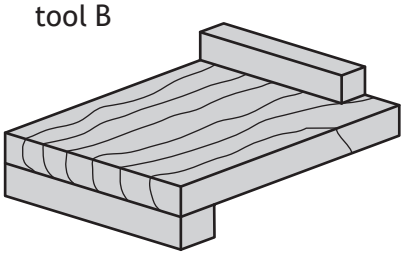

(g) Name these tools. **2**

Tool A _____

Tool B _____

**[Turn over**

MARKS | DO NOT WRITE IN THIS MARGIN

**2. (continued)**

(h) Explain the purpose of **stopping** the material before sanding and applying a surface finish. **1**

_____

_____

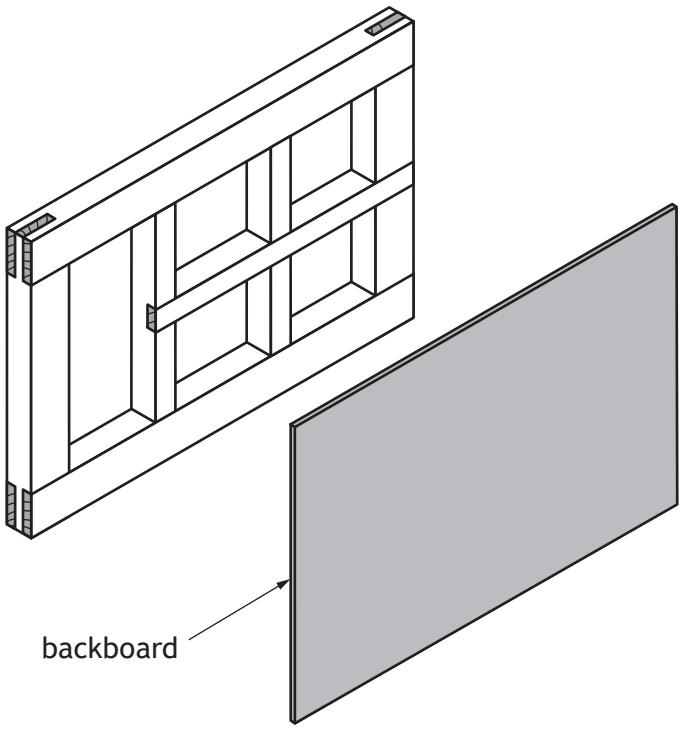

A manufactured board was used for the backboard of the picture frame.

(i) State two different manufactured boards that are suitable for the backboard, **other than** plywood. **2**

1 _____

2 _____

[Turn over for next question

DO NOT WRITE ON THIS PAGE

DO NOT WRITE IN THIS MARGIN

**3.** A DVD storage unit and its working drawings are shown below.

**Note: All sizes are in millimetres. Hidden detail omitted for clarity.**

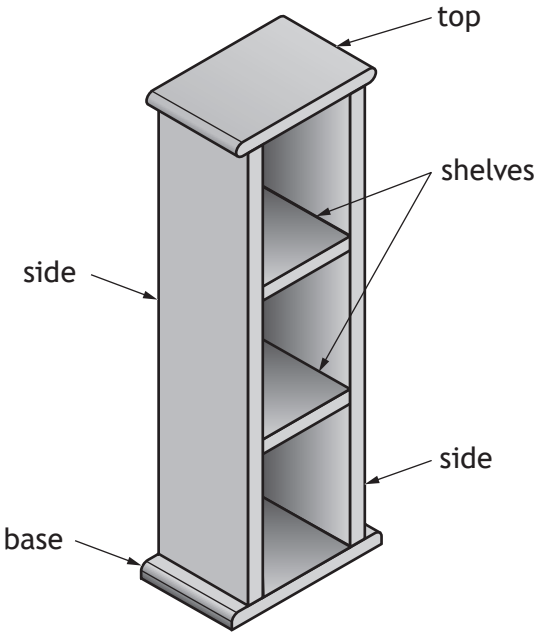


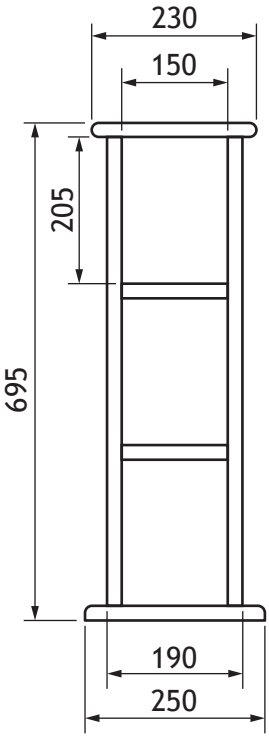


Elevation

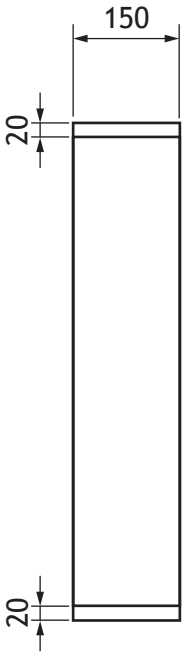


End Elevation

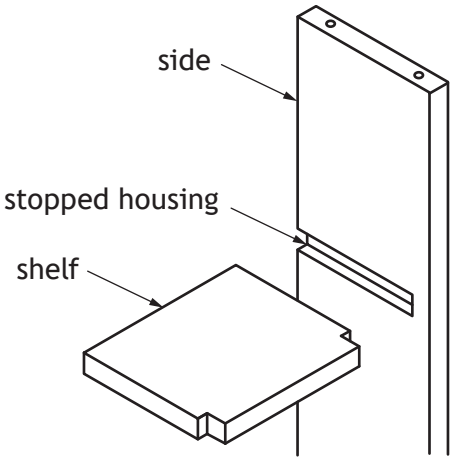


stopped housing for shelves cut to half depth

MARKS | DO NOT WRITE IN THIS MARGIN

**3. (continued)**

(a) Complete the cutting list below, using the information in the working drawings shown opposite. **4**

| Cutting list | | | | | |
|---|---|---|---|---|---|
| **Part** | **Quantity** | **Material** | **Length** | **Breadth** | **Thickness** |
| Top | 1 | red pine | 230 | 150 | 20 |
| Sides | 2 | red pine | | 150 | 20 |
| Shelves | | red pine | | 150 | 20 |
| Base | 1 | red pine | | 150 | 20 |

The stopped housing shown opposite was cut to half the depth of the sides.

(b) Describe how the marking gauge was set to half depth without the use of a rule. **2**

You may use sketches to support your answer.

**3. (continued)**

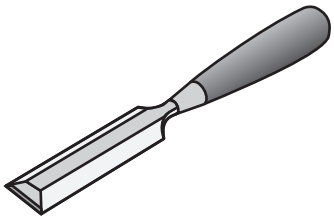

The stopped housing was cut using a bevel edged chisel.

(c) State one health and safety check that was made **on the tool** before chiselling out the waste material. **1**

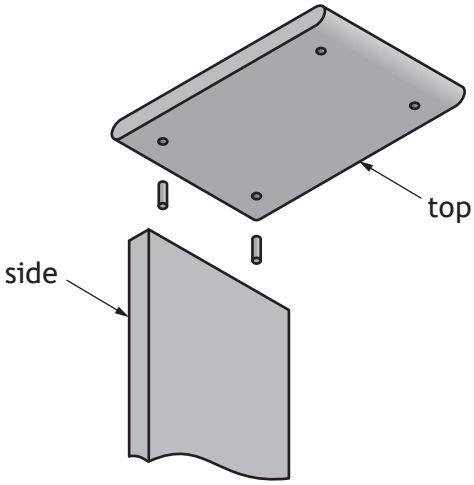

The joint shown was used to join the top to the sides of the DVD storage unit.

(d) Name this joint. **1**

MARKS | DO NOT WRITE IN THIS MARGIN

**3. (continued)**

(e) The pillar drill shown was used to drill the holes in the top and sides.

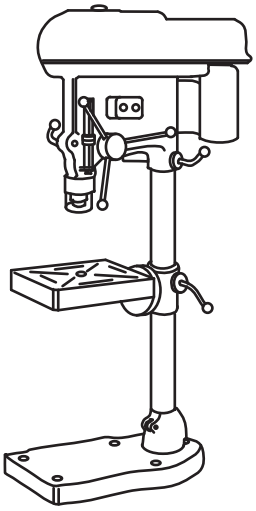

The holes were drilled using the drill bit shown below.

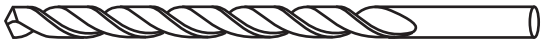

(i) State the name of this type of drill bit. **1**

_____

(ii) Describe two methods of ensuring the holes are drilled to a depth of 10 mm using the pillar drill. **2**

Method 1 _____

_____

_____

Method 2 _____

_____

_____

**[Turn over**

MARKS | DO NOT WRITE IN THIS MARGIN

**3. (e) (continued)**

(iii) In the workshop, personal health and safety is a priority.

State three **personal** health and safety checks that should be carried out before the pillar drill is switched on. **3**

Check 1 _____

_____

Check 2 _____

_____

Check 3 _____

_____

MARKS | DO NOT WRITE IN THIS MARGIN

**3. (continued)**

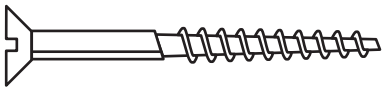

The base was attached to the sides using the type of screw shown.

(f) Name this type of screw. **1**

_____

(g) Explain why this type of screw was used instead of a round head screw. **1**

_____

_____

The DVD storage unit was dry cramped before final assembly.

(h) Explain what is meant by the term 'dry cramping'. **1**

_____

_____

_____

(i) Name a suitable wood glue that would be used when assembling the DVD storage unit. **1**

_____

**[Turn over**

MARKS | DO NOT WRITE IN THIS MARGIN

**4.**

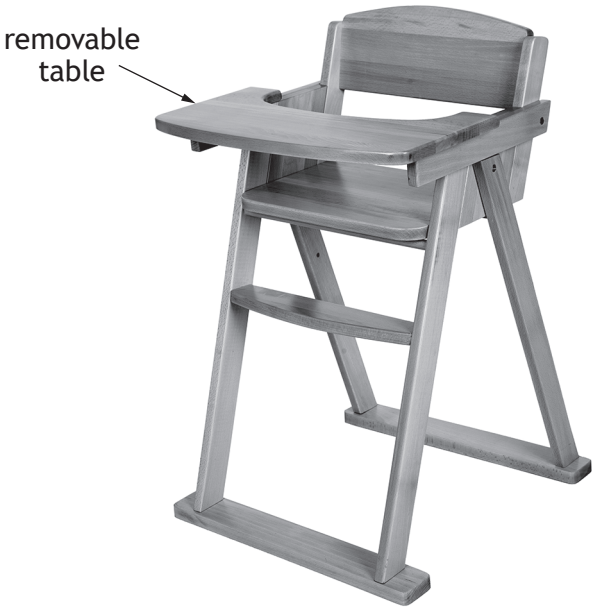

A wooden highchair made from solid wood is shown.

A manufactured board was used for the removable table.

Manufactured boards are constructed in different ways.

(a) Two manufactured boards considered for the removable table were plywood and veneered chipboard.

(i) Describe how plywood is constructed. **1**

You may use sketches to support your answer.

MARKS | DO NOT WRITE IN THIS MARGIN

**4. (a) (continued)**

(ii) Describe how chipboard is constructed. **1**

You may use sketches to support your answer.

Solid wood was also considered for the removable table before plywood was chosen.

(b) State two reasons why plywood was the preferred choice over solid wood. **2**

Reason 1 _____

_____

Reason 2 _____

_____

**[Turn over**

**4. (continued)**

(c) Abrasive paper was used to prepare the surface of the solid wood prior to applying a finish to the highchair.

(i) Tick the box below that shows the correct direction of sanding. **1**

1

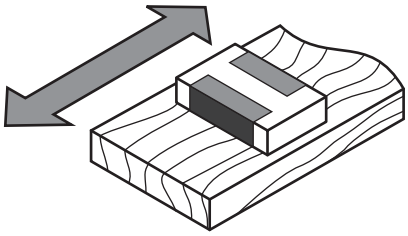

☐

2

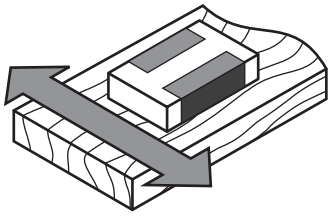

☐

A damp cloth was used to wet the solid wood during the surface preparation process.

(ii) Explain why a damp cloth was applied to the surface of the solid wood. **1**

_____

_____

(d) Three grades of abrasive paper were used in the surface preparation process. They were 80, 120 and 240 grit.

(i) State which grade of abrasive paper was used last when preparing the surface. **1**

_____

(ii) Explain why this grade of abrasive paper was selected. **1**

_____

_____

**4. (continued)**

(e) A range of finishes were considered for the wooden highchair, although some of them were not suitable.

(i) State two suitable wood finishes that could be used for the wooden highchair. **2**

1 _____

2 _____

(ii) Explain why some finishes are not suitable for the wooden highchair. **1**

_____

_____

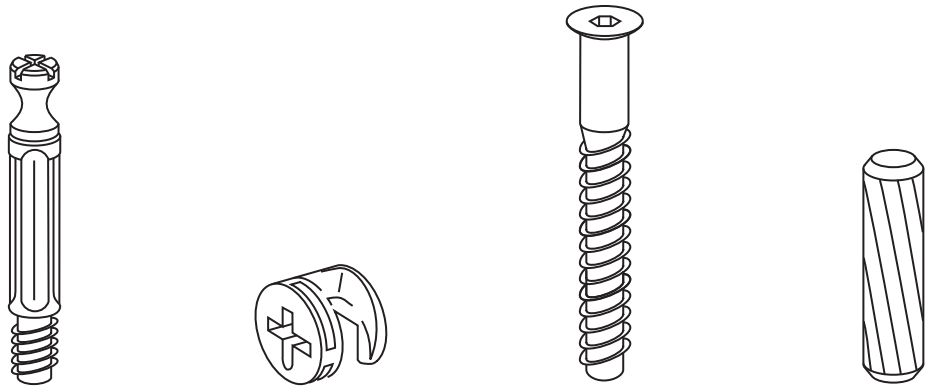

The fixings shown were used in the manufacture of the highchair.

(f) State the collective name for these fixings. **1**

_____

**[END OF QUESTION PAPER]**

MARKS | DO NOT WRITE IN THIS MARGIN

## ADDITIONAL SPACE FOR ANSWERS

*X862750126*

MARKS | DO NOT WRITE IN THIS MARGIN

## ADDITIONAL SPACE FOR ANSWERS

*X862750127*

**[BLANK PAGE]**

**DO NOT WRITE ON THIS PAGE**

*Acknowledgement of copyright*
Question 4 (a) Eviled/shutterstock.com